1D0-571 Q&As

CIW V5 Security Essentials

Pass CIW 1D0-571 Exam with 100% Guarantee

Free Download Real Questions & Answers **PDF** and **VCE** file from:

https://www.pass2lead.com/1d0-571.html

100% Passing Guarantee
100% Money Back Assurance

Following Questions and Answers are all new published by CIW Official Exam Center

Instant Download After Purchase
100% Money Back Guarantee
365 Days Free Update
800,000+ Satisfied Customers

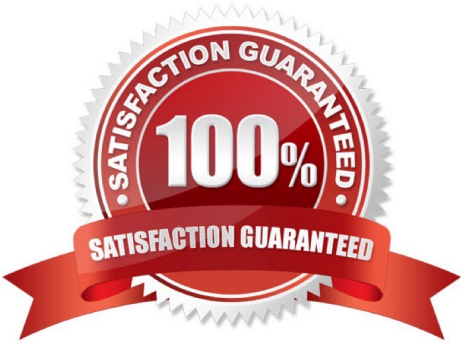

QUESTION 1

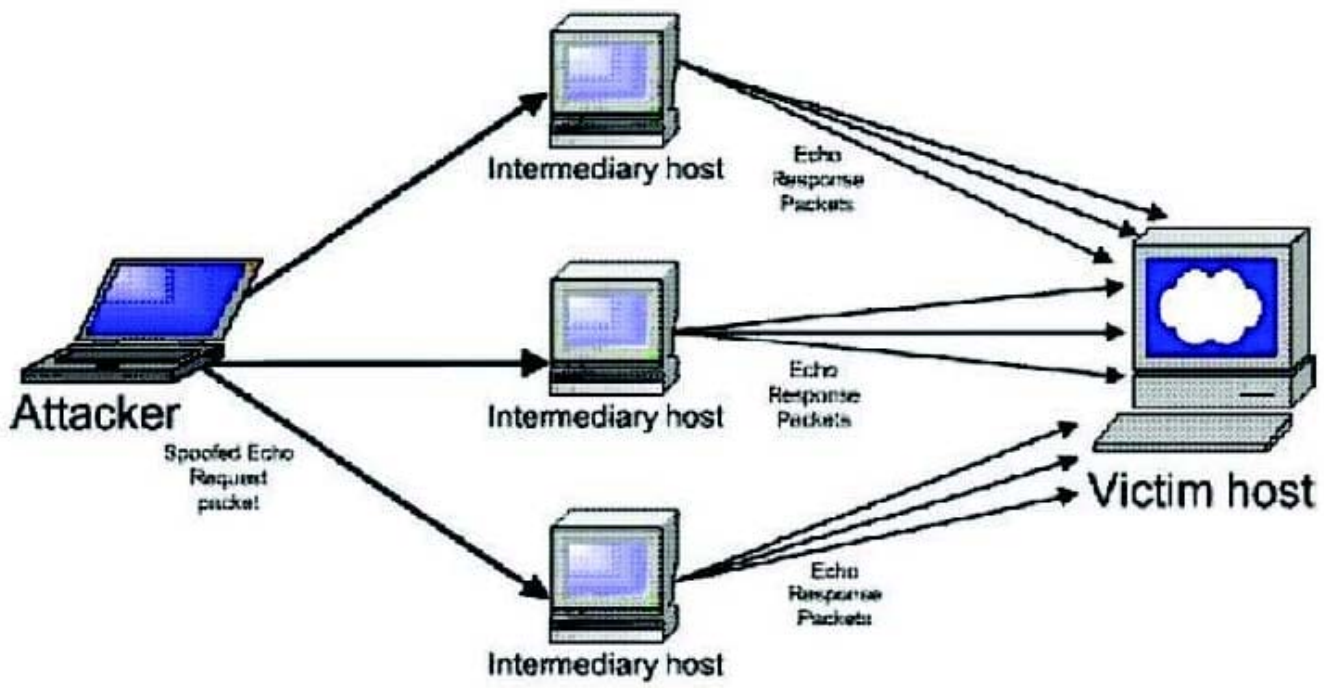

Consider the following diagram:

Which type of attack is occurring?

A. Polymorphic virus-based attack

B. Denial-of-service attack

C. Distributed denial-of-service attack

D. Man-in-the-middle attack using a packet sniffer

Correct Answer: C

QUESTION 2

Which of the following standards is used for digital certificates?

A. DES

B. Diffie-Hellman

C. X.509

D. RC5

Correct Answer: C

QUESTION 3

What is the primary drawback of using symmetric-key encryption?

A. Key transport across a network

B. Speed of encryption

C. Denial-of-service attacks

D. Inability to support convergence traffic

Correct Answer: A

QUESTION 4

Consider the following image: From the information in this image, what type of attack is occurring?

```
james@jamey: ~
File  Edit  View  Terminal  Tabs  Help
james@jamey:~$ sudo john /etc/shadow
[sudo] password for james:
Created directory: /root/.john
Loaded 1 password hash (FreeBSD MD5 [32/32])
guesses: 0  time: 0:00:00:13 60% (2)  c/s: 6120  trying: Valerie3
guesses: 0  time: 0:00:00:14 64% (2)  c/s: 6132  trying: Bootsie5
guesses: 0  time: 0:00:00:18 80% (2)  c/s: 6151  trying: 7faust
guesses: 0  time: 0:00:00:19 84% (2)  c/s: 6159  trying: 5benoit
guesses: 0  time: 0:00:00:20 88% (2)  c/s: 6163  trying: Marlboros
guesses: 0  time: 0:00:00:22 96% (2)  c/s: 6163  trying: Lasering
guesses: 0  time: 0:00:00:23 (3)  c/s: 6114  trying: machons
guesses: 0  time: 0:00:00:24 (3)  c/s: 6108  trying: 49072007
guesses: 0  time: 0:00:00:25 (3)  c/s: 6103  trying: motin
guesses: 0  time: 0:00:00:26 (3)  c/s: 6106  trying: abent1
guesses: 0  time: 0:00:00:27 (3)  c/s: 6108  trying: sunka1
guesses: 0  time: 0:00:00:33 (3)  c/s: 6122  trying: molasa
guesses: 0  time: 0:00:00:34 (3)  c/s: 6118  trying: binams
guesses: 0  time: 0:00:00:35 (3)  c/s: 6117  trying: seacal
guesses: 0  time: 0:00:00:39 (3)  c/s: 6130  trying: suphiele
guesses: 0  time: 0:00:00:40 (3)  c/s: 6130  trying: croutier
guesses: 0  time: 0:00:00:43 (3)  c/s: 6147  trying: 46633313
guesses: 0  time: 0:00:00:44 (3)  c/s: 6154  trying: stumbown
guesses: 0  time: 0:00:00:45 (3)  c/s: 6159  trying: mr137
```

A. A man-in-the-middle attack

B. A brute-force attack

C. A connection-hijacking attack

D. A spoofingattackD.A spoofing attack

Correct Answer: B

QUESTION 5

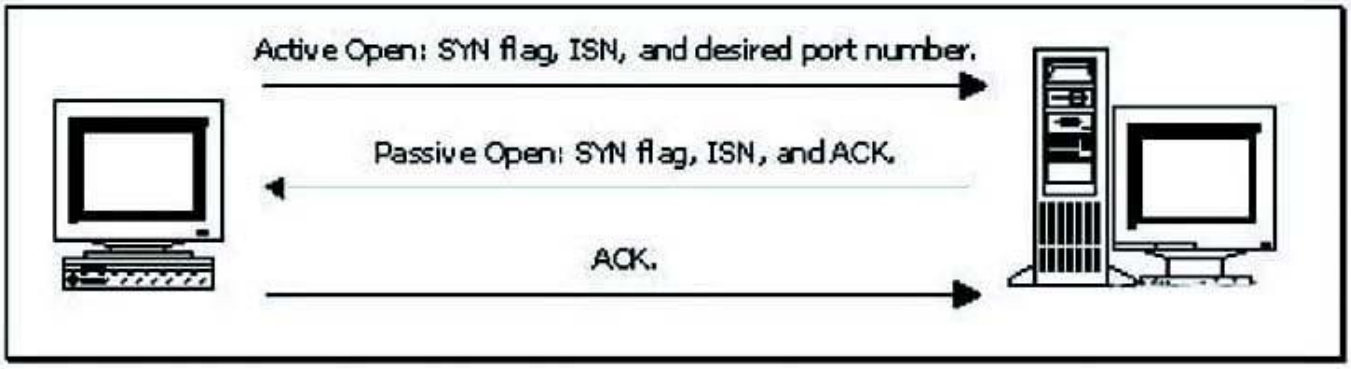

Consider the following diagram:

Which of the following best describes the protocol activity shown in the diagram, along with the most likely potential threat that accompanies this protocol?

A. The ICMP Time Exceeded message, with the threat of a denial-of-service attack

B. The SIP three-way handshake, with the threat of a buffer overflow

C. The TCP three-way handshake, with the threat of a man-in-the-middle attack

D. The DNS name query, with the threat of cache poisoning

Correct Answer: C

1D0-571 PDF Dumps 1D0-571 Exam Questions 1D0-571 Braindumps