OG0-021 Q&As

ArchiMate 2 Part 1 Examination

Pass The Open Group OG0-021 Exam with 100% Guarantee

Free Download Real Questions & Answers **PDF** and **VCE** file from:

https://www.pass4lead.com/OG0-021.html

100% Passing Guarantee
100% Money Back Assurance

Following Questions and Answers are all new published by The Open Group Official Exam Center

Instant Download After Purchase
100% Money Back Guarantee
365 Days Free Update
800,000+ Satisfied Customers

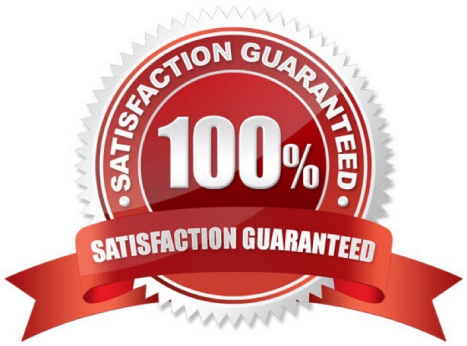

QUESTION 1

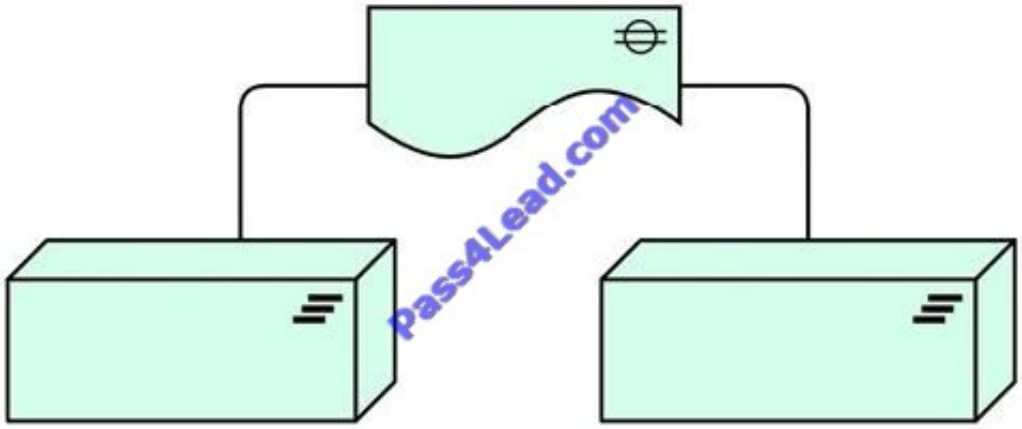

Consider the following diagram:

Which of the following best describes what this diagram represents?

A. Two plateaus with a transition architecture

B. A deliverable exchanged between two projects

C. A gap associated with two plateaus

D. Two nodes connected by a communication path

Correct Answer: C

QUESTION 2

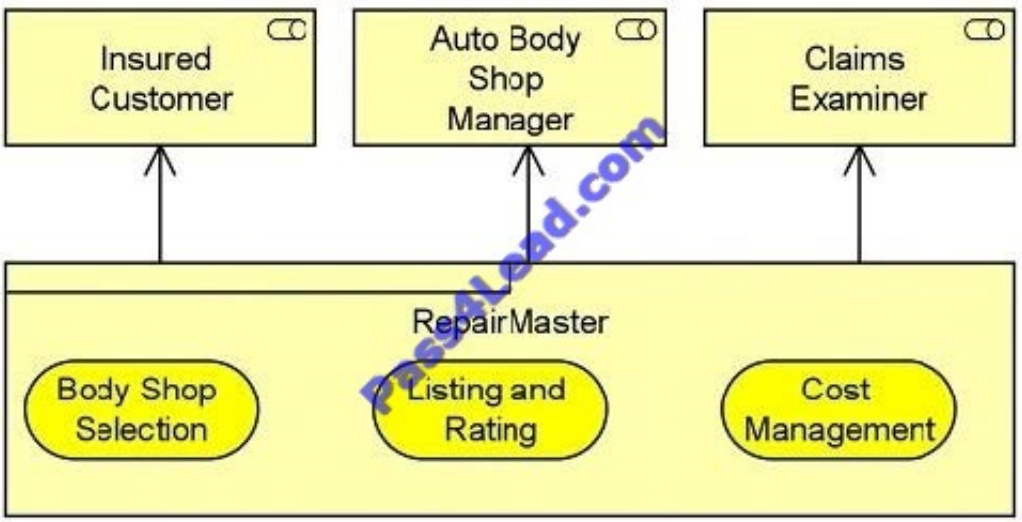

The PRO-FIT division of ArchiSurance has a new offering that is described by the following diagram:

Which of the following statements most accurately interprets this diagram?

A. RepairMaster is a business product that includes three services and is used by three different roles

B. RepairMaster is a business service that includes three products and is used by three different business actors

C. RepairMaster is a business object that holds information about three different services, and is accessed by three different roles

D. RepairMaster is a business product that delivers three different kinds of value to the three different roles that use it

Correct Answer: A

QUESTION 3

Consider the following statements:

1.

An application component is a self-contained unit of functionality.

2.

An application component may perform one or more application functions.

3.

The name of an application component should preferably be a noun. Which of the following answers regarding the statement is correct?

A. 1 and 2 are correct, 3 is not correct

B. 2 and 3 are correct, 1 is not correct

C. 1 and 3 are correct, 2 is not correct

D. 1, 2 and 3 are all correct

Correct Answer: D

QUESTION 4

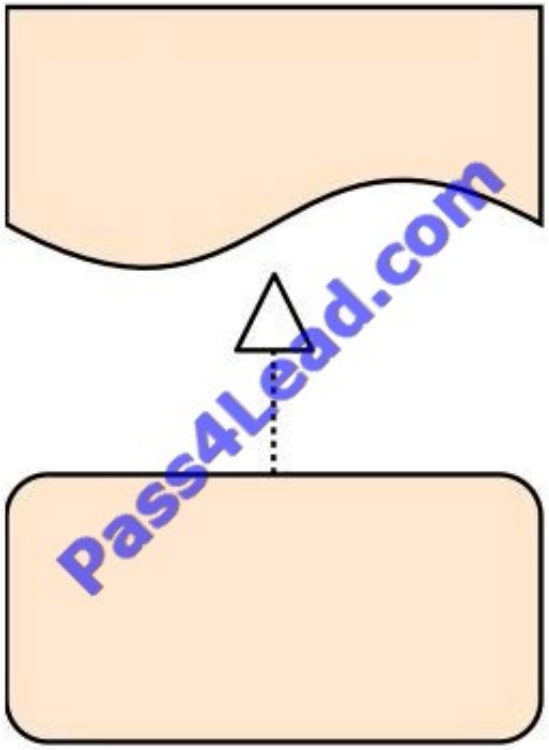

Consider the following diagram: Which of the following best describes what this diagram represents?

A. A work package that realizes a deliverable

B. A business process that realizes a representation

C. A work package that realizes a gap

D. A plateau that realizes a gap

Correct Answer: A

QUESTION 5

In ArchiMate viewpoint classification, which of the following lists the three types of architecture that support the purpose dimension?

A. Modeling, Analyzing, Communicating

B. Modeling, Deciding, Analyzing

C. Creating, Deciding, Communicating

D. Designing, Deciding, Informing

Correct Answer: D

Latest OG0-021 Dumps OG0-021 Exam Questions OG0-021 Braindumps

To Read the Whole Q&As, please purchase the Complete Version from Our website.

Try our product !

100% Guaranteed Success
100% Money Back Guarantee
365 Days Free Update
Instant Download After Purchase
24x7 Customer Support
Average 99.9% Success Rate
More than 800,000 Satisfied Customers Worldwide
Multi-Platform capabilities - Windows, Mac, Android, iPhone, iPod, iPad, Kindle

We provide exam PDF and VCE of Cisco, Microsoft, IBM, CompTIA, Oracle and other IT Certifications.
You can view Vendor list of All Certification Exams offered:

https://www.pass4lead.com/allproducts

Need Help

Please provide as much detail as possible so we can best assist you.
To update a previously submitted ticket:

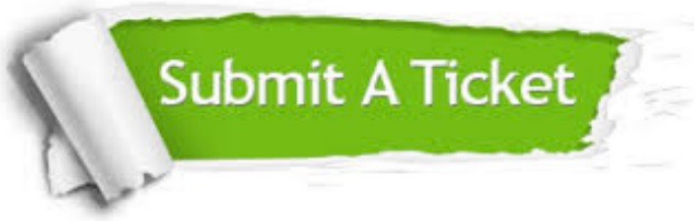

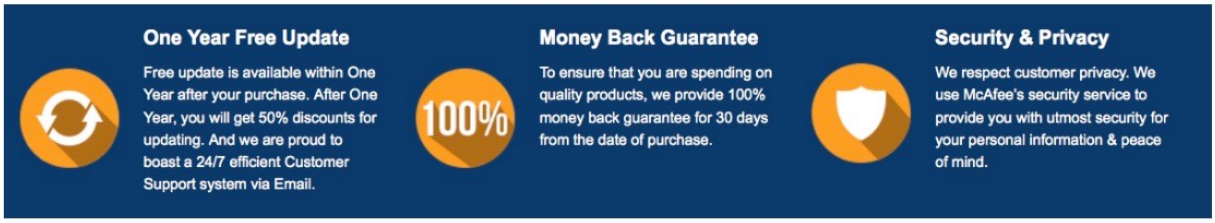

Any charges made through this site will appear as Global Simulators Limited.
All trademarks are the property of their respective owners.
Copyright © pass4lead, All Rights Reserved.