OG0-023 Q&As

ArchiMate 2 Combined Part 1 and 2 Examination

Pass The Open Group OG0-023 Exam with 100% Guarantee

Free Download Real Questions & Answers **PDF** and **VCE** file from:

https://www.pass4lead.com/og0-023.html

100% Passing Guarantee
100% Money Back Assurance

Following Questions and Answers are all new published by The Open Group Official Exam Center

Instant Download After Purchase
100% Money Back Guarantee
365 Days Free Update
800,000+ Satisfied Customers

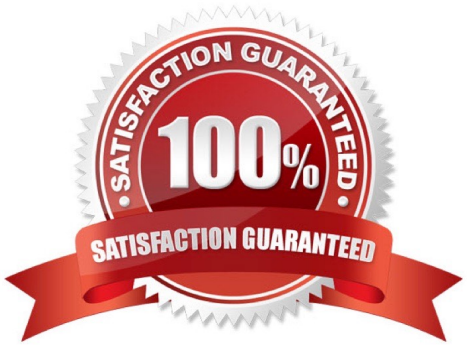

QUESTION 1

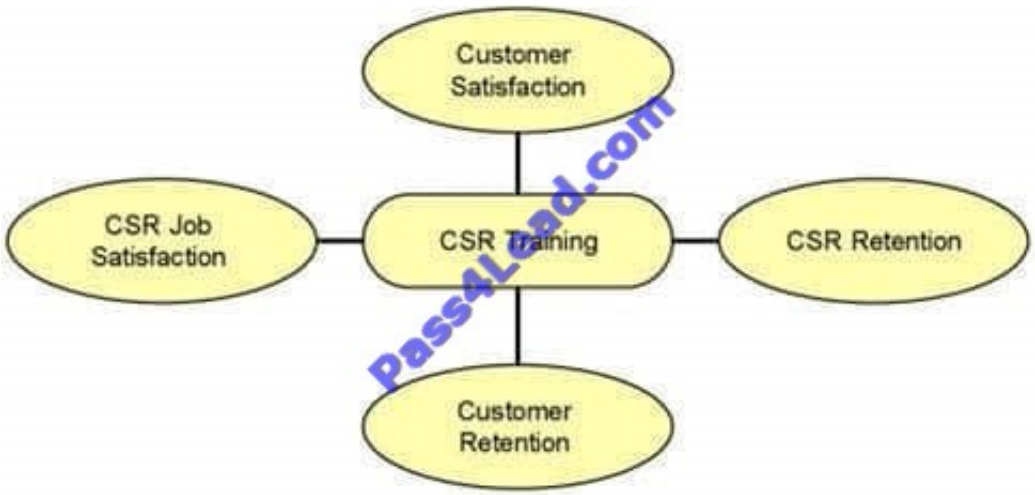

Consider the following diagram, in which CSR stands for Customer Service Representative:

Which of the following statement is expressed by the diagram?

A. CSR Training has four key modules, each focusing on a different topic

B. The CSR Training business service is valuable in four different ways

C. CSR Training is a basic service, upon which four sub-services depend

D. CSR Training accesses four different types of information

Correct Answer: B

QUESTION 2

Which of the following answers correctly describes the junction relationship?

A. It connects structural relationships of different types

B. It connects dynamic relationships of the same type

C. It connects dynamic relationships of different types

D. It connects structural relationships of the same type

Correct Answer: B

QUESTION 3

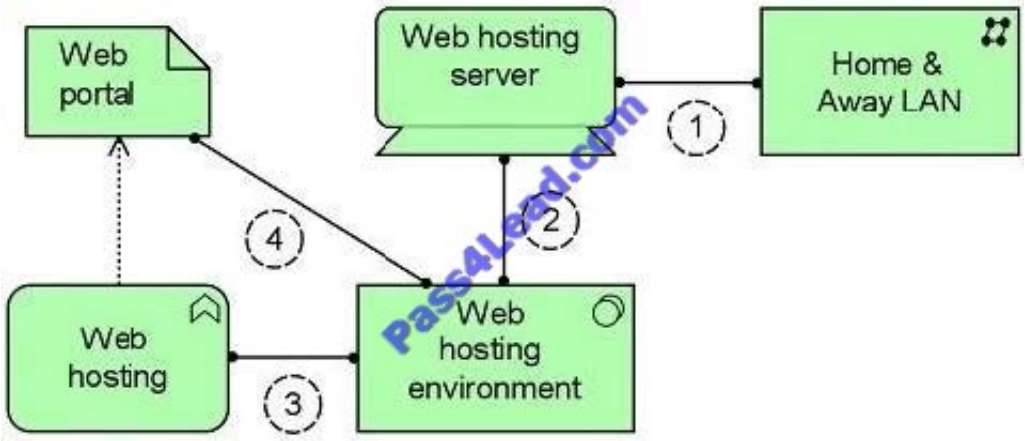

Consider the following diagram:

Which of the numbered assignment relationships is not allowed according to the ArchiMate metamodel?

A. Number 1

B. Number 2

C. Number 3

D. Number 4

Correct Answer: A

QUESTION 4

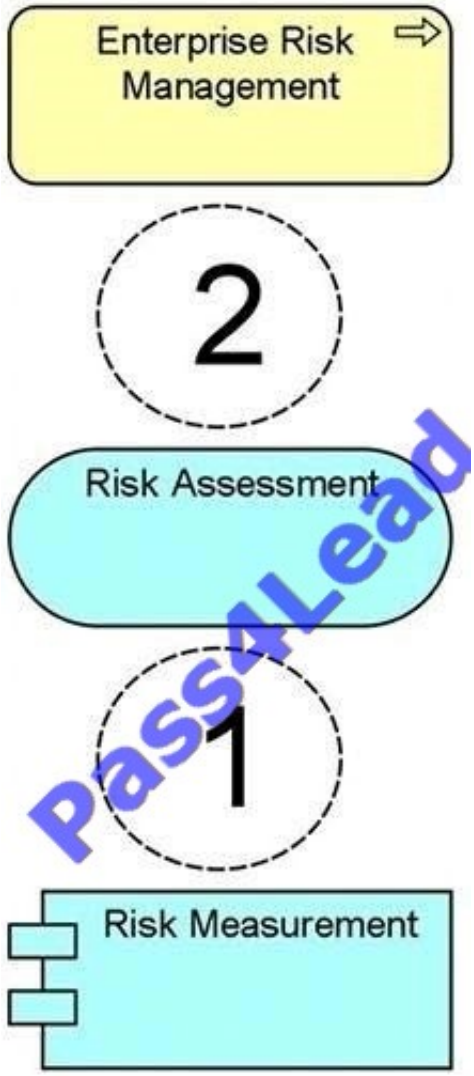

ArchiSurance, a Risk Assessment service provided by a Risk Measurement application enables actuaries to assess and mitigate financial risks as part of the Enterprise Risk Management process.

Which combination of relationships, when added to this diagram, would best represent this situation?

A. 1. Realization and 2. Assignment

B. 1. Used by and 2. Realization

C. 1.Realization and 2. Realization

D. 1. Realization and 2. Used By

Correct Answer: D

QUESTION 5

The Application Co-operation viewpoint describes the relationships between application components in terms of the information flows between them, or in terms of the services they offer and use.

Which of the following concepts cannot be used in an Application Co-operation view?

A. Business object

B. Location

C. Application interface D. Data object

Correct Answer: A

OG0-023 VCE Dumps OG0-023 Practice Test OG0-023 Exam Questions

To Read the Whole Q&As, please purchase the Complete Version from Our website.

Try our product !

100% Guaranteed Success
100% Money Back Guarantee
365 Days Free Update
Instant Download After Purchase
24x7 Customer Support
Average 99.9% Success Rate
More than 800,000 Satisfied Customers Worldwide
Multi-Platform capabilities - Windows, Mac, Android, iPhone, iPod, iPad, Kindle

We provide exam PDF and VCE of Cisco, Microsoft, IBM, CompTIA, Oracle and other IT Certifications.
You can view Vendor list of All Certification Exams offered:

https://www.pass4lead.com/allproducts

Need Help

Please provide as much detail as possible so we can best assist you.
To update a previously submitted ticket:

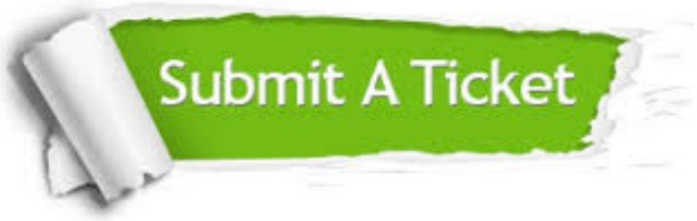

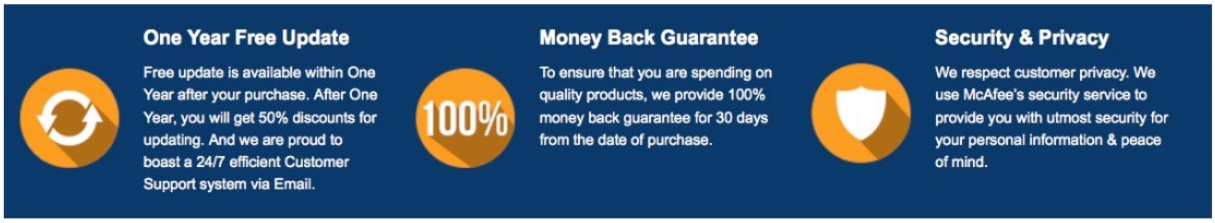

Any charges made through this site will appear as Global Simulators Limited.
All trademarks are the property of their respective owners.
Copyright © pass4lead, All Rights Reserved.